Angles, Lines, and Line Segments

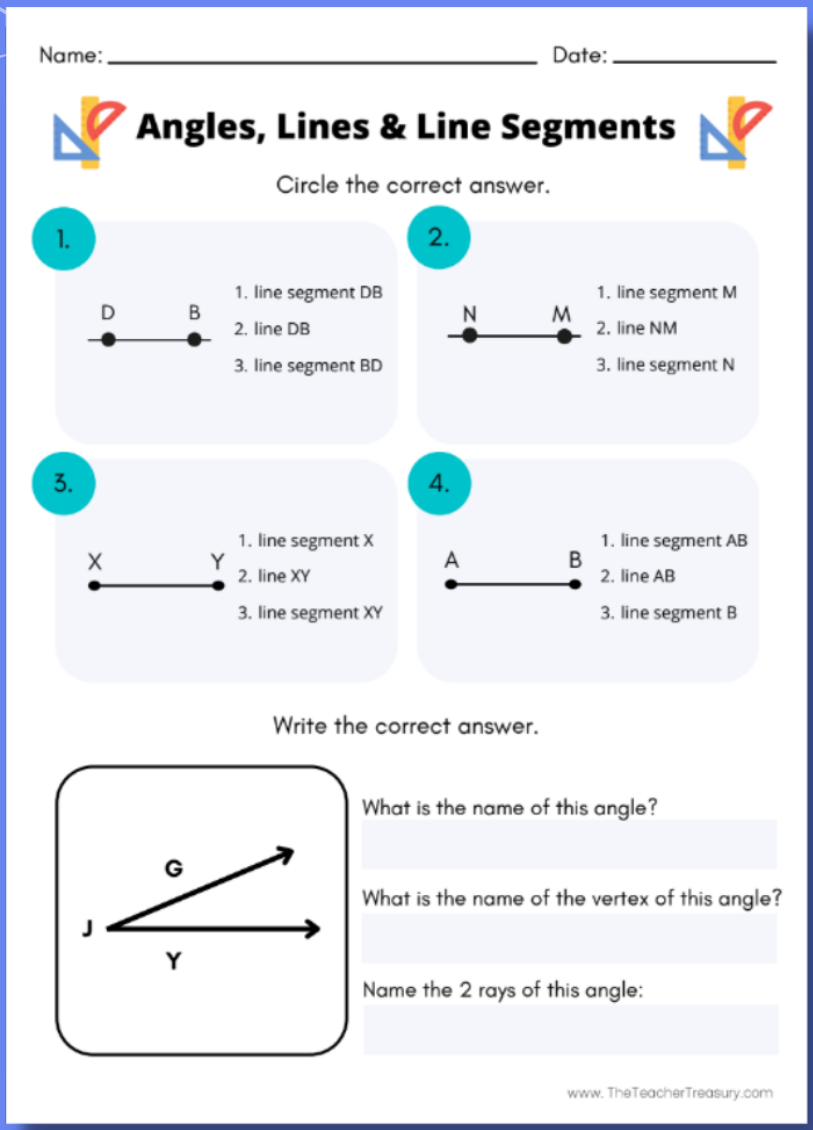

Name: _____ Date: _____

Angles, Lines & Line Segments

Circle the correct answer.

1.

D B

1. line segment DB
2. line DB
3. line segment BD

2.

N M

1. line segment M
2. line NM
3. line segment N

3.

X Y

1. line segment X
2. line XY
3. line segment XY

4.

A B

1. line segment AB
2. line AB
3. line segment B

Write the correct answer.

G J Y

What is the name of this angle?

What is the name of the vertex of this angle?

Name the 2 rays of this angle:

www. TheTeacherTreasury.com

Free Download

www.TheTeacherTreasury.com

Name: _____ Date: _____

Angles, Lines & Line Segments

Circle the correct answer.

1.

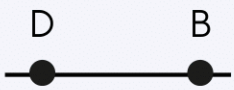

1. line segment DB
2. line DB
3. line segment BD

2.

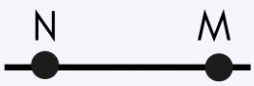

1. line segment M
2. line NM
3. line segment N

3.

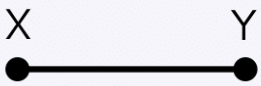

1. line segment X
2. line XY
3. line segment XY

4.

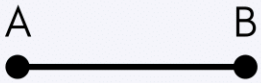

1. line segment AB
2. line AB
3. line segment B

Write the correct answer.

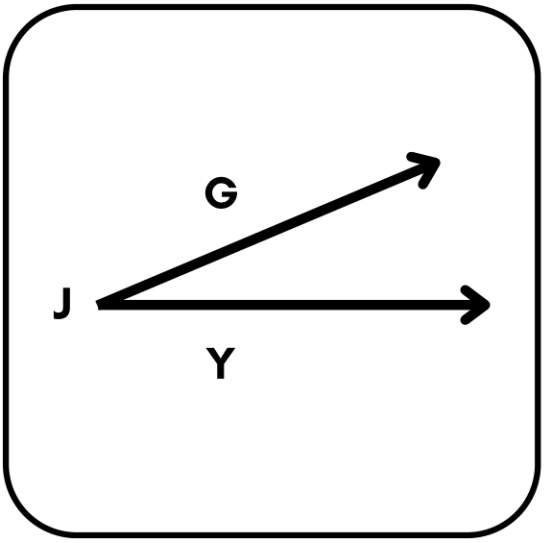

What is the name of this angle?

What is the name of the vertex of this angle?

Name the 2 rays of this angle:

ACKNOWLEDGEMENTS

Borders, fonts, and graphics by

Canva

FOLLOW US!

Follow, Tweet, Pin, & Share!

Thank you for downloading!

www.TheTeacherTreasury.com

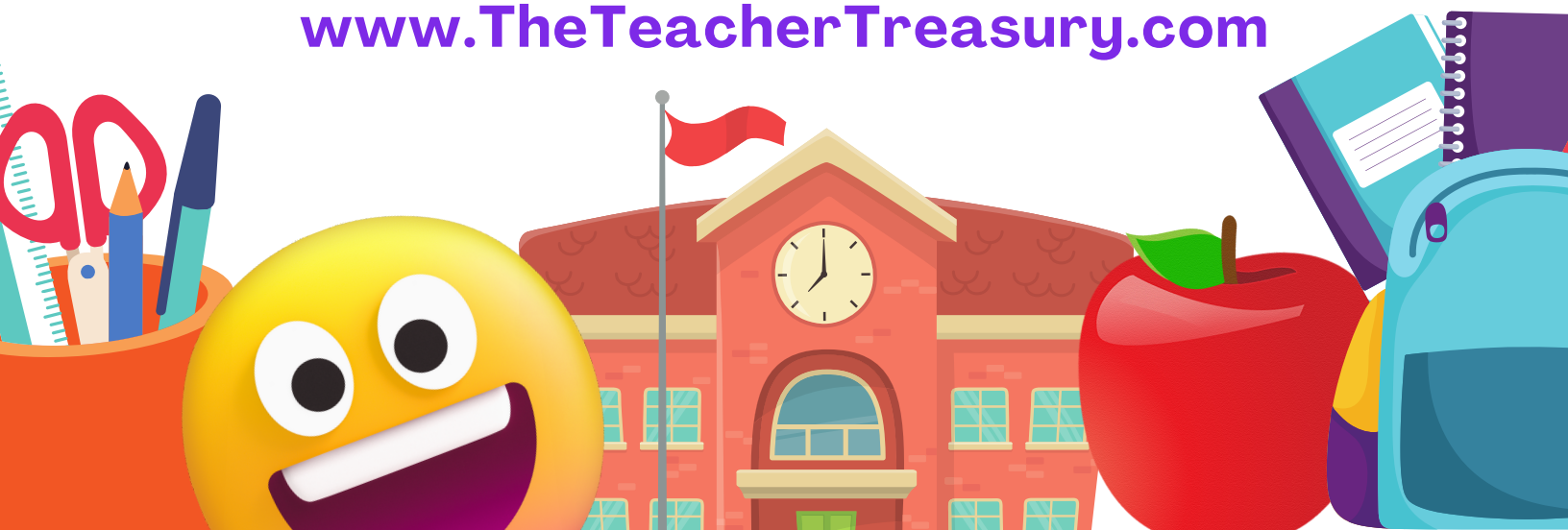

HELP US GROW

Please take a moment to tell other educators about our website and resources.

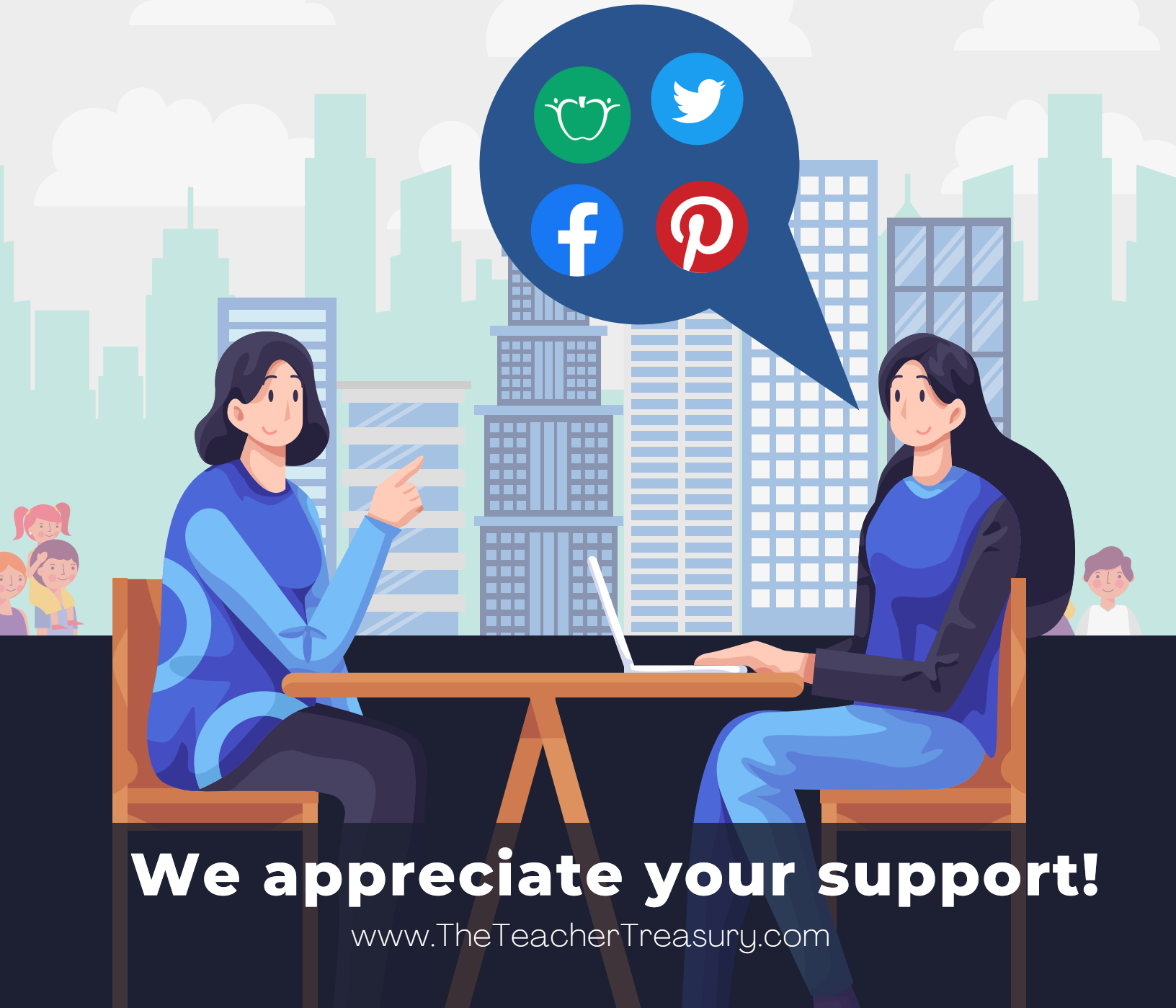

We appreciate your support!

www.TheTeacherTreasury.com